SANSKAR SCHOOL

Grade -2
Assignment -35
1st March 2021 (Monday)

English

Day 1

Comprehension

II. Read the passage carefully:

Once a policeman was travelling from Andaman to Kolkata in a ship with his trained dog. The policeman stood on the deck to watch the open sea. Suddenly, the dog fell into the sea. The dog was struggling to save its life. The policeman immediately ran to the captain. He requested him to stop the ship and save the dog's life. The captain widened his eyes and said, "Save a dog? Are you joking? We have some fixed rules to follow. We save only human beings. If any human being falls, we will stop the ship and save him/her."

Hearing this, the policeman jumped into the sea. The captain immediately stopped the ship. He lowered a lifeboat to save the policeman and his dog. Both the policeman and the dog were pulled into the ship safely.

A. Tick (✓) the correct answers.

1. The policeman had a trained _____ with him.
   (a) cat ☐ (b) dog ☐
   (c) lion ☐ (d) bear ☐
2. The ship was sailing across a/an
   (a) ocean ☐ (b) sea ☐
   (c) pond ☐ (d) river ☐
3. The policeman was sailing from Andaman to _____
   (a) Chennai ☐ (b) Mumbai ☐
   (c) Goa ☐ (d) Kolkata ☐

B. Write the opposites of the following words:

1. safe _____ 2. stop _____
3. life _____ 4. fixed _____

Day 2

Reading of 'The Elephant' on page 125

Maths

Day 1

Practice of Division

Q1. Divide and find Quotient and Remainder:

a) $38 \div 7$
b) $110 \div 12$
c) $36 \div 6$
d) $42 \div 9$
e) $50 \div 8$
f) $73 \div 13$
g) $60 \div 15$
h) $56 \div 14$

***** Revise tables 2 to 15**

Day 2

Practice of Division

Word Problems

a) There are 108 apples to be placed in 12 baskets equally. How many apples will you keep in each basket?

b) There are 91 toffees to be distributed among 13 friends equally. How many toffees will you give to each friend?

c) There are 126 pencils to be kept in 14 pencil boxes equally. How many pencils will you keep in each pencil box?

d) There are 105 pictures to be drawn on board by students. If teacher calls out 15 students, how many pictures will each student draw?

***** Revise tables 2 to 15**

Hindi

Day 1

कहानी

शेरूदा

अभ्यास-कार्य – १

१. शब्दों के लिंग बदलकर लिखें :

राजा – _____ लड़का – _____

गाय – _____ घोड़ा – _____

आदमी – _____ मोर – _____

२. संयुक्त व्यंजन से दो-दो शब्द बनाकर लिखें :

म्म – _____ _____

क्क – _____ _____

स्त – _____ _____

क्ख – _____ _____

त्त – _____ _____

ब्ब – _____ _____

३. शब्द से पहले उचित विशेषण लगाएँ :

_____ बंदर _____ शेर

_____ आम _____ पेड़

_____ गाजर _____ भोजन

Day 2

अभ्यास-कार्य – २

१. रिक्त स्थान भरें :

(क) शेरूदा बहुत बड़ा _____ था ।

(ख) वह बहुत _____ हो गया था ।

(ग) जंगल के सभी _____ उसके लिए _____ लेकर आते थे ।

(घ) एक छोटा _____ कूदता हुआ शेरूदा के लिए एक _____ लेकर आया ।

(च) एक हरा _____ उसके लिए _____ और _____ आम लेकर आया ।

२. रेफ़ और पदेन लगाकर तीन-तीन शब्द लिखें :

सूर्य - _____ _____ _____

प्रकाश - _____ _____ _____

- **स्वस्थ जीवन जीने के लिए हमें क्या-क्या करना चाहिए ? कुछ वाक्यों द्वारा अपने विचार व्यक्त करें ।**

UOI

Day 1

Theme: Where we are in place and time

Formative Assessment 2

Conceptual Understanding: Impact due to discoveries in our daily life.

Task: Reflect on role of discoveries in making our life better.

Criteria	Exemplary(4)	Accomplished(3)	Developing(2)	Beginning(1)

Content	Accurate and very well sorted	A good range of sorting is done	Satisfactorily sorted	Sorted with the help of clues
Thinking skill	Displays excellent critical thinking skills	Displays good critical thinking skills	Displays Satisfactory critical thinking skills	Displays critical thinking skills with help
ATL Research Skill	Accurate and very well displayed	Adequately performed	Satisfactorily displayed	Need to develop

Formative Assessment 2

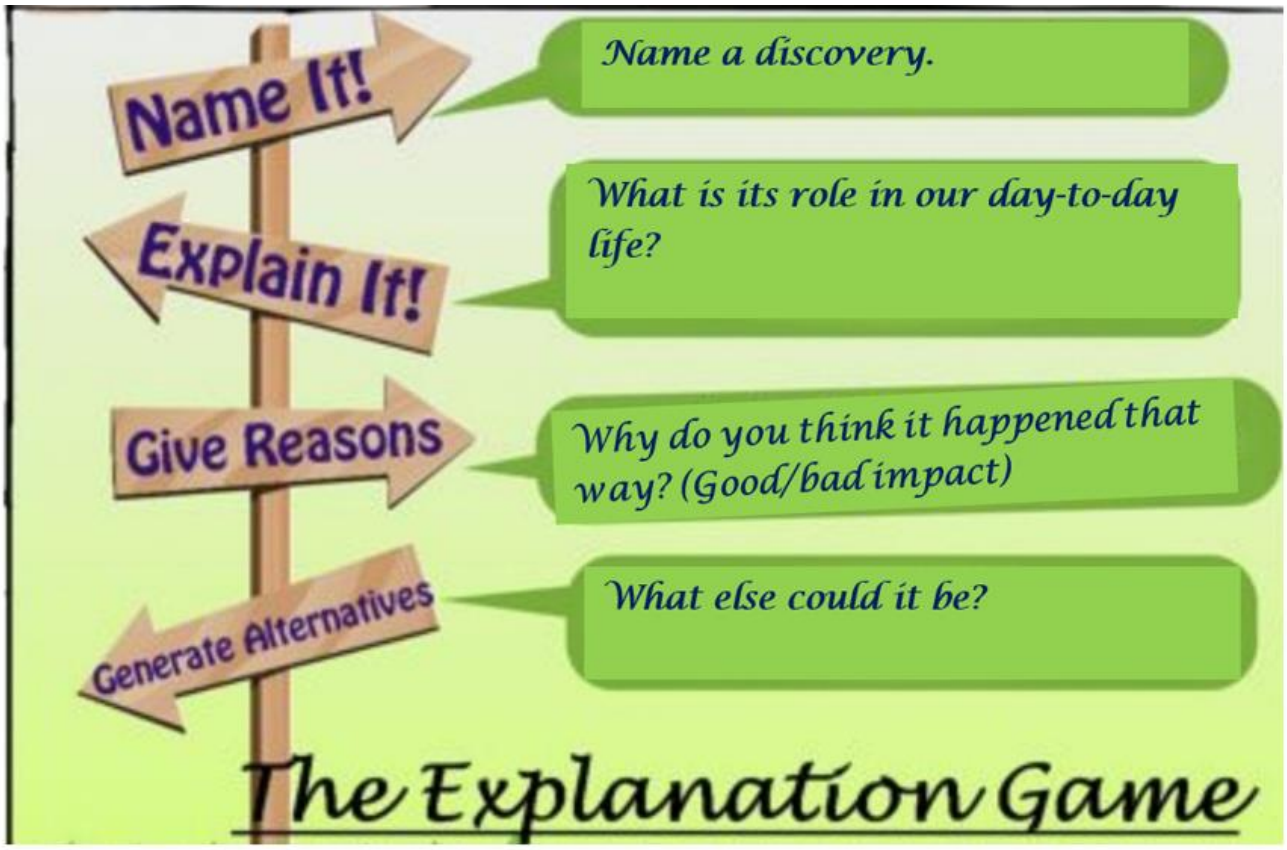

Through Explanation Game (VTR) explore the few queries.

Day 2

The Story of Tea

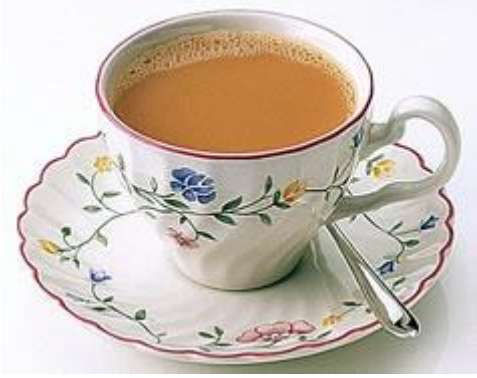

There is a very simple way to make a good cup of tea. In order to get the proper flavour of tea, the water must be boiling when it hits the teabag. It is very important that the teapot is warmed up to make sure that your tea remains hot.

The first people who started to drink tea were in China. At first it was used as a medical drink. Then, 1200 years later tea became a popular drink and from China it spread to Japan and then to other countries.

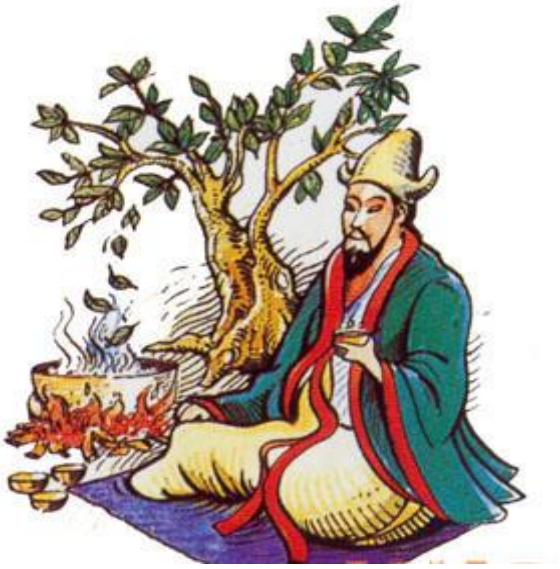

The most common legend about the discovery of tea, is that leaves from a tea tree fell into an emperor's cup of boiling water. The emperor was curious and decided to try some of the new liquid. He liked the liquid. Since that strange beginning, many people started to drink tea.

Task: Read the passage and think about other discoveries that happened around the world.

GK

Music for You

40

Sports and Entertainment

We all love music. People who play music are called musicians. Musicians across the world use different musical instruments to play music.

Identify these musical instruments.

1

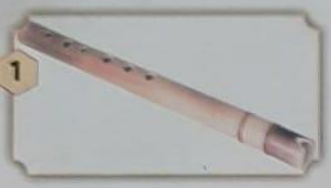

2

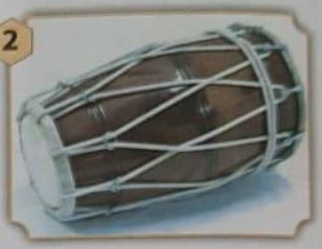

3

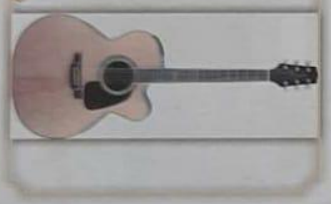

4

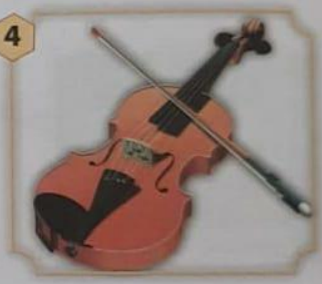

5

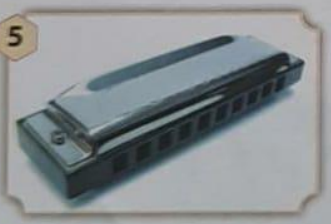

6

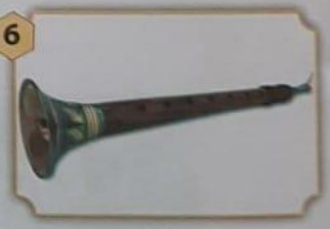

7

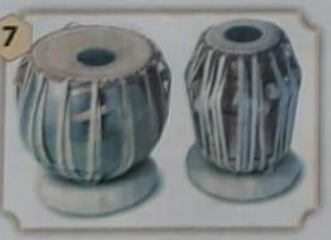

8

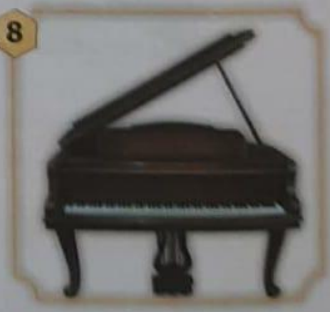

HELP BOX

(a) Mouth Organ
(b) Dholak
(c) Flute
(d) Violin
(e) Shehnai
(f) Piano
(g) Tabla
(h) Guitar

1	
2	
3	
4	
5	
6	
7	
8	

41 Sports Break

There are a large number of sports. We take part in a sport activity for pleasure and to gain professional excellence.

Identify the sports shown here.

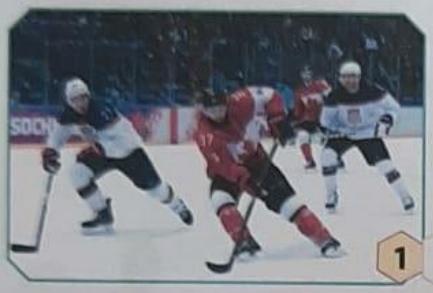

1

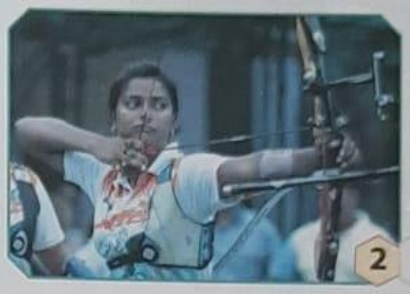

2

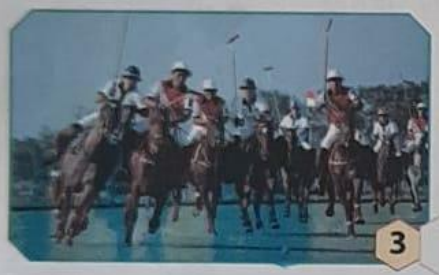

3

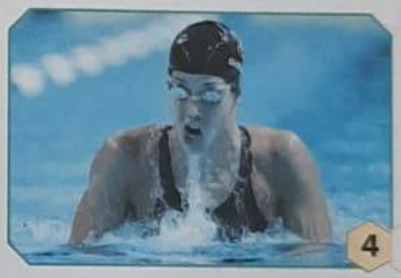

4

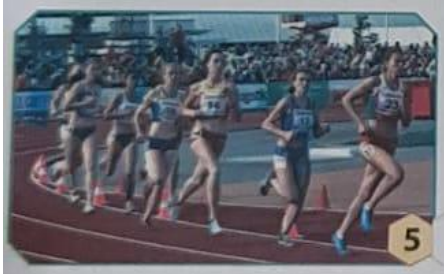

5

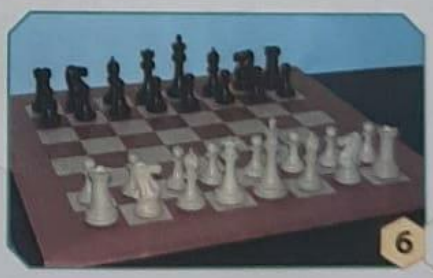

6

HELP BOX

(a) Polo (b) Athletics (c) Archery
(d) Ice Hockey (e) Chess (f) Swimming

Music

Name the instruments you discover in virtual class and write five lines on your favourite musical instrument (what is it, why do you like it, how does it look)

Checklist

- Good thinker
- Knowledgeable
- Timely submission

Writing Practice:

हिंदी सुलेख पुस्तिका में पृष्ठ: 23, 24 करो